Calcul & Maths

Associer les nombres aux poissons correspondants 1 :

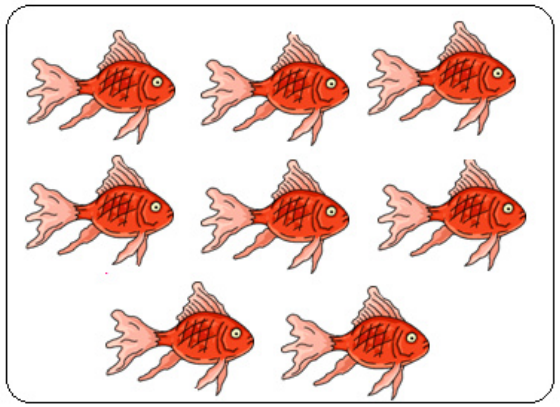

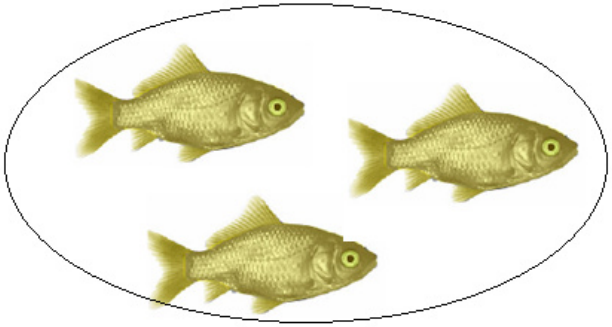

3 7 8

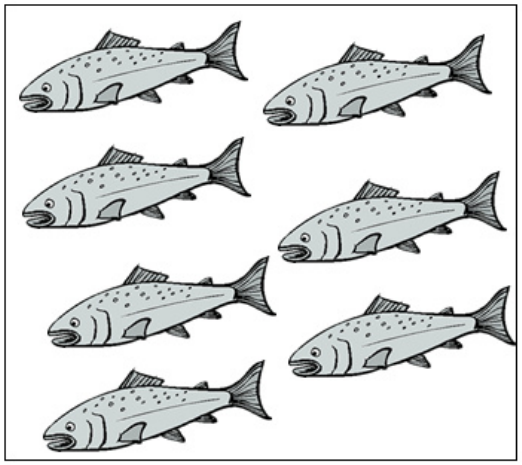

Associer les clés aux coffres correspondants 2[1] :

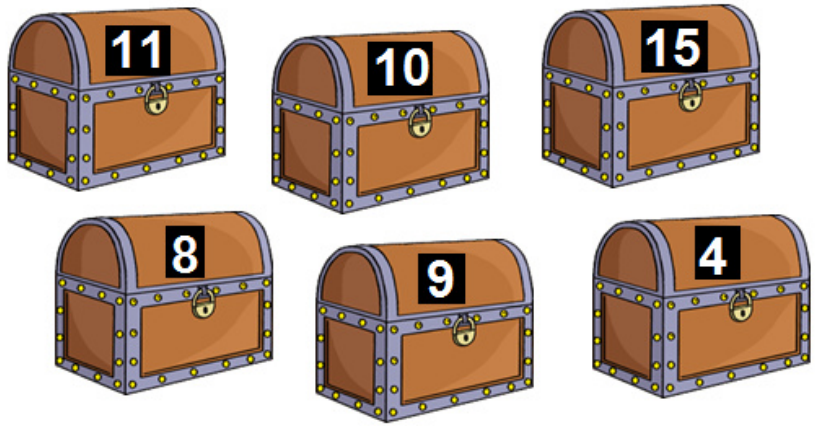

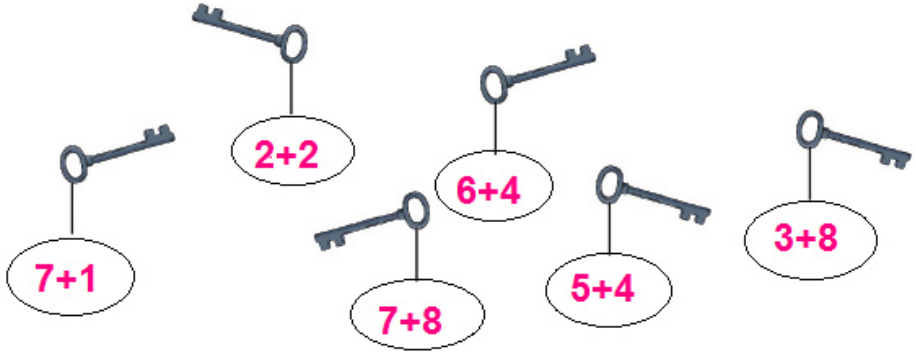

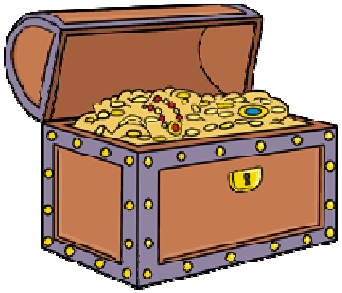

[1] Cet exercice provient du site : www.generation5.fr